Analogue Time – O'clock

What's the time?

Draw hands on the clocks to show the time. Remember to draw a short hand to show hours and a long hand to show minutes. Try to point the hands as accurately as you can.

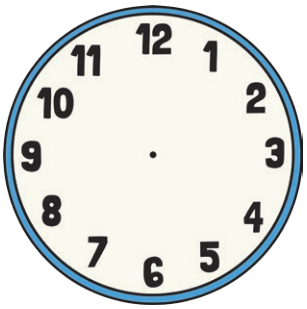
2 o'clock

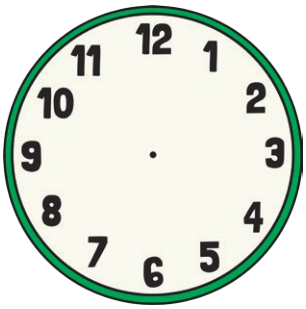
5 o'clock

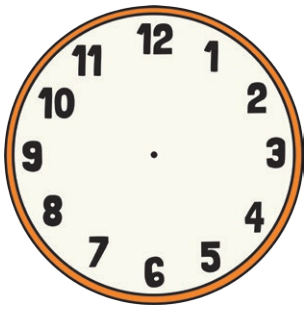
10 o'clock

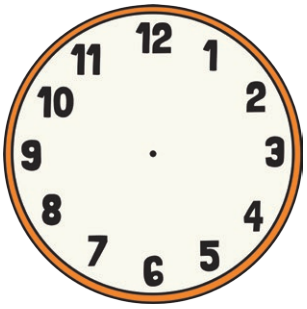
8 o'clock

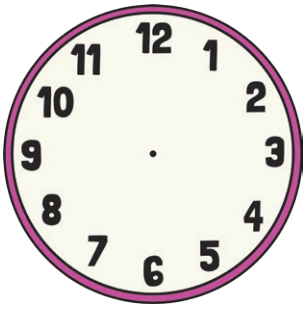
12 o'clock

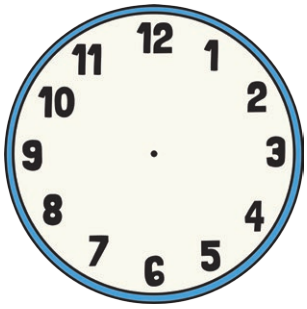
3 o'clock

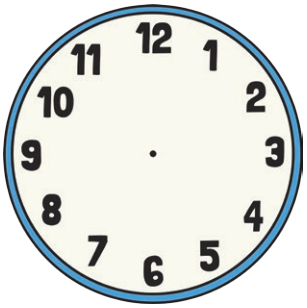
9 o'clock

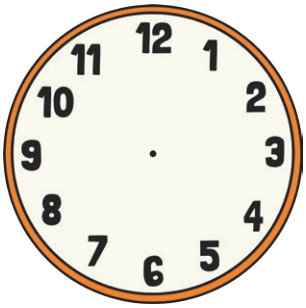
7 o'clock

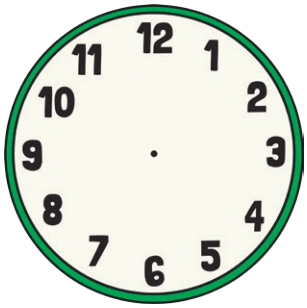
1 o'clock

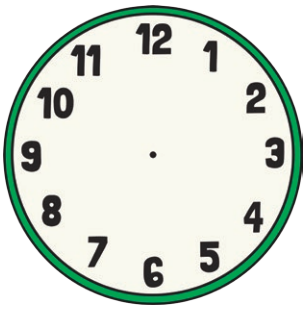
4 o'clock

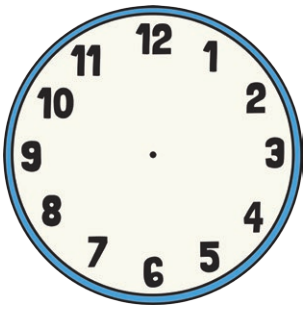
11 o'clock

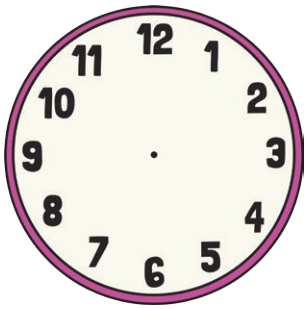
6 o'clock

Analogue Time – O'clock **Answers**

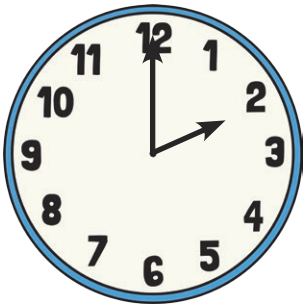
2 o'clock

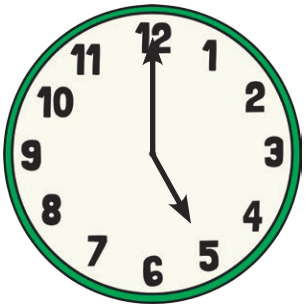
5 o'clock

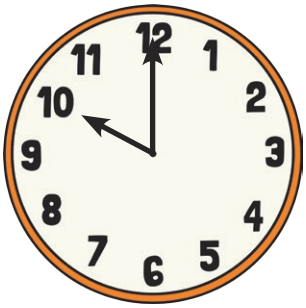
10 o'clock

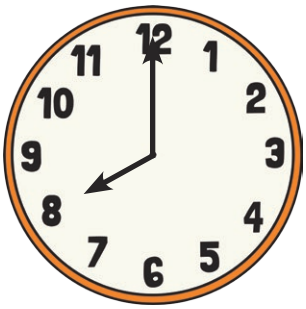
8 o'clock

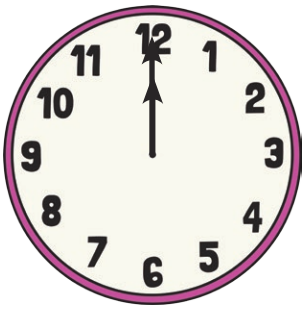
12 o'clock

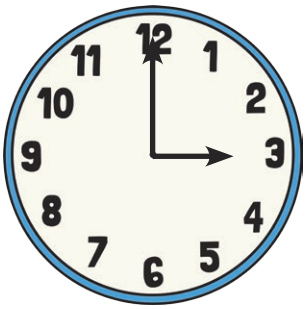
3 o'clock

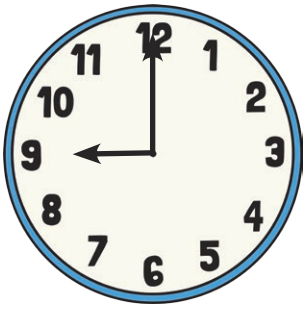
9 o'clock

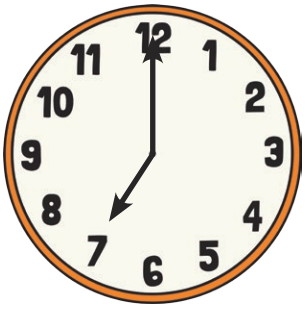
7 o'clock

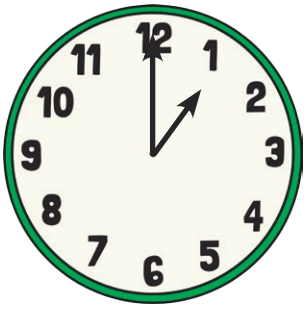
1 o'clock

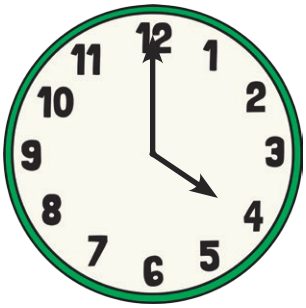
4 o'clock

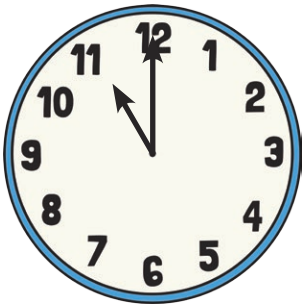
11 o'clock

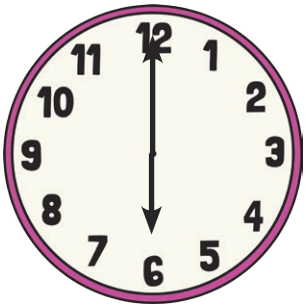
6 o'clock